Lihtmurd ja liigmurd

1.

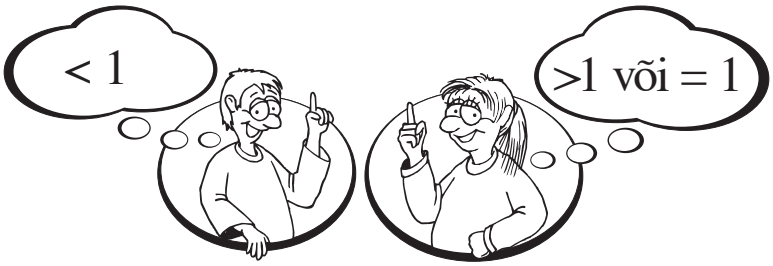

Kui suur osa kujundist on värvitud?
   Täida tabel.

Kujund	Murd	Lihtmurd	Liigmurd
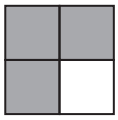	$\frac{3}{4}$	X	
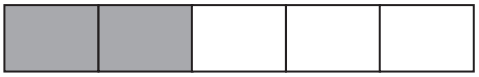			
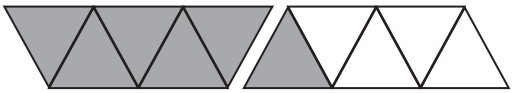	$\frac{6}{5}$		X
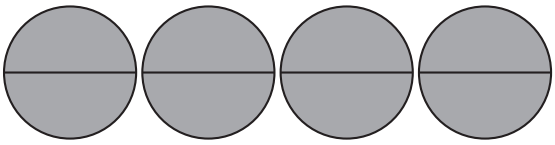			
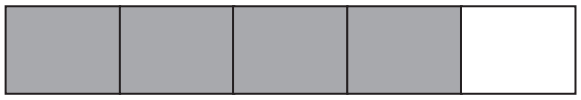			
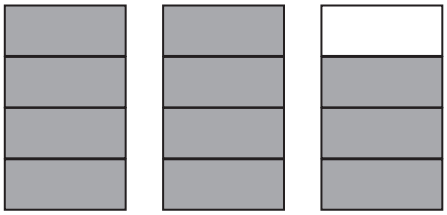			
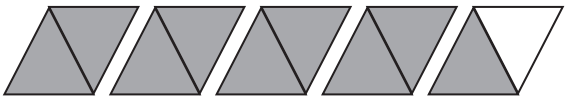			

2. Värvi nõutud osa kujundist.

Täida tabel.

Murd	Kujund	Lihtmurd	Liigmurd
$\frac{3}{4}$	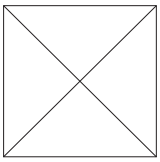	X	
$\frac{4}{3}$	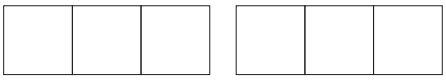		
$\frac{4}{2}$	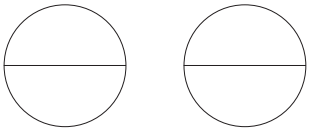		
$\frac{19}{4}$	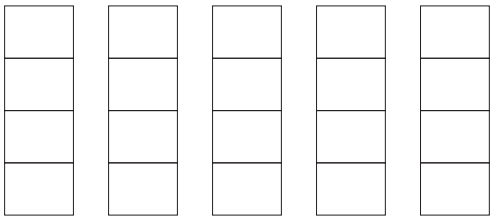		
$\frac{13}{5}$	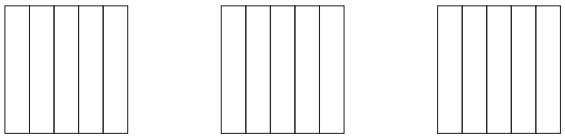		
$\frac{4}{6}$	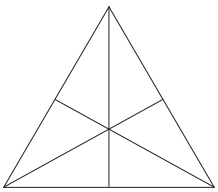		